Worksheet

Class:- 1st

Subject:- Math

Contact no:- 9103204492

Name of teacher:- Neeru khanna

Q1: write the name of the shapes?

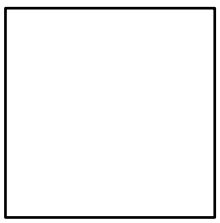

_____

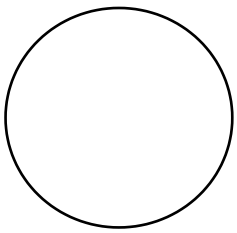

_____

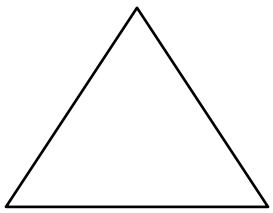

_____

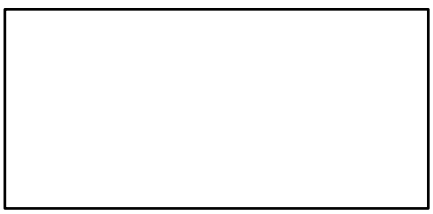

_____

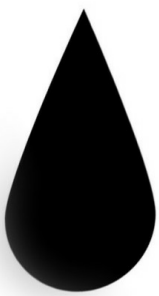

_____

Q2:

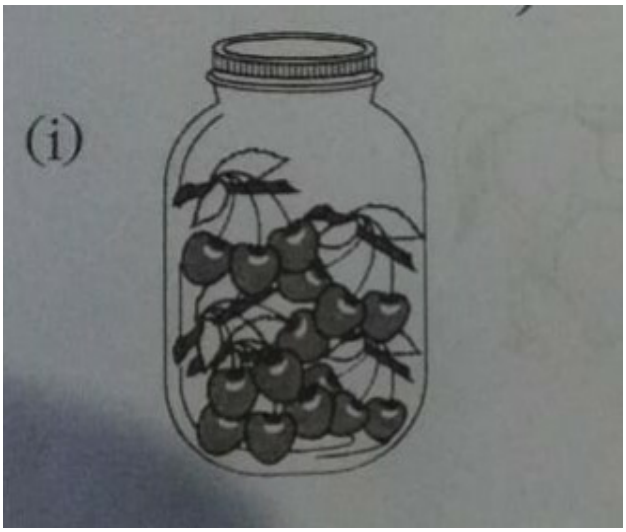

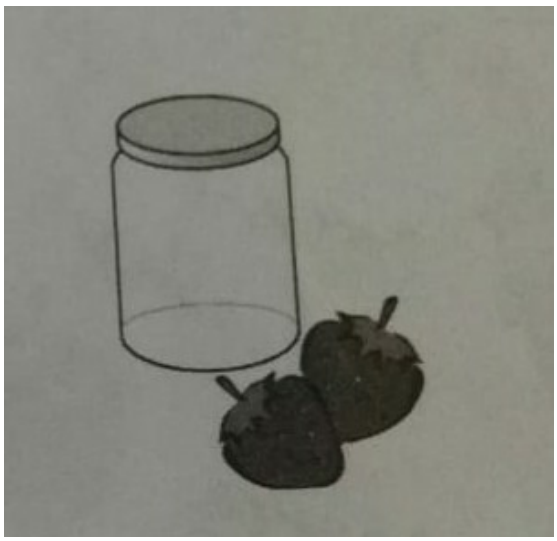

Tick(✓) the objects which are inside.

Q3:

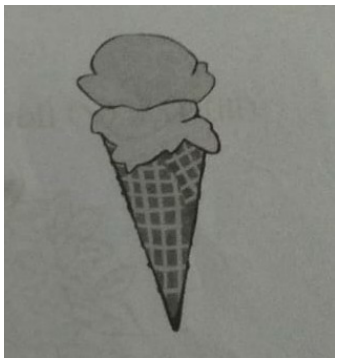

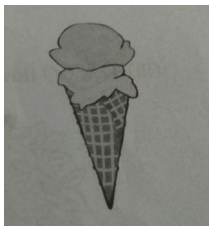

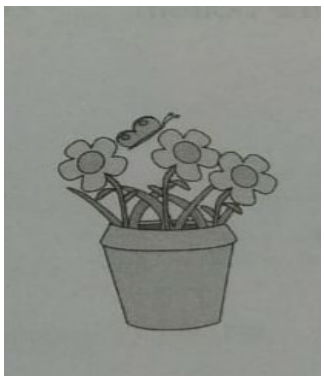

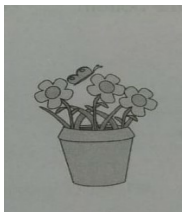

Tick(✓) the pictures which are <u>Biggest</u> and

Cross (×) the pictures which are <u>Smallest</u> in each part.

Q4: Tick(√) the pot at bottom

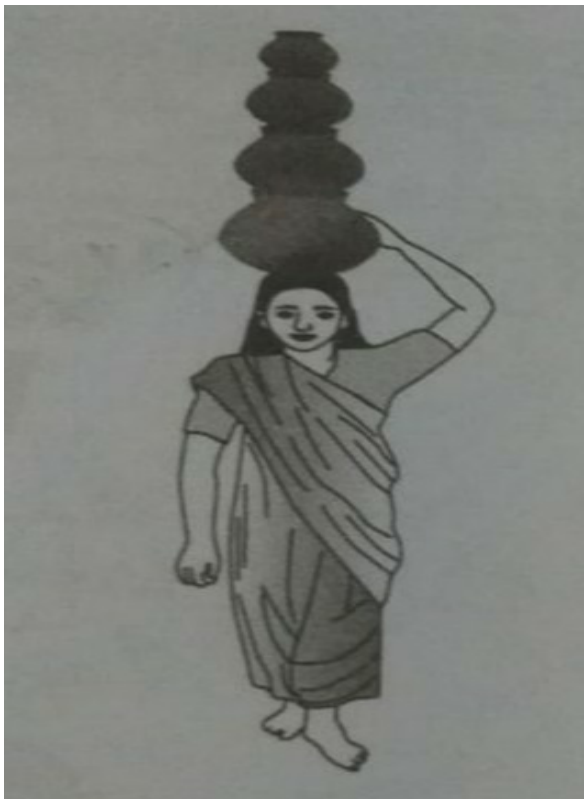

Q: Tick(√)the bird which is nearest to the tree

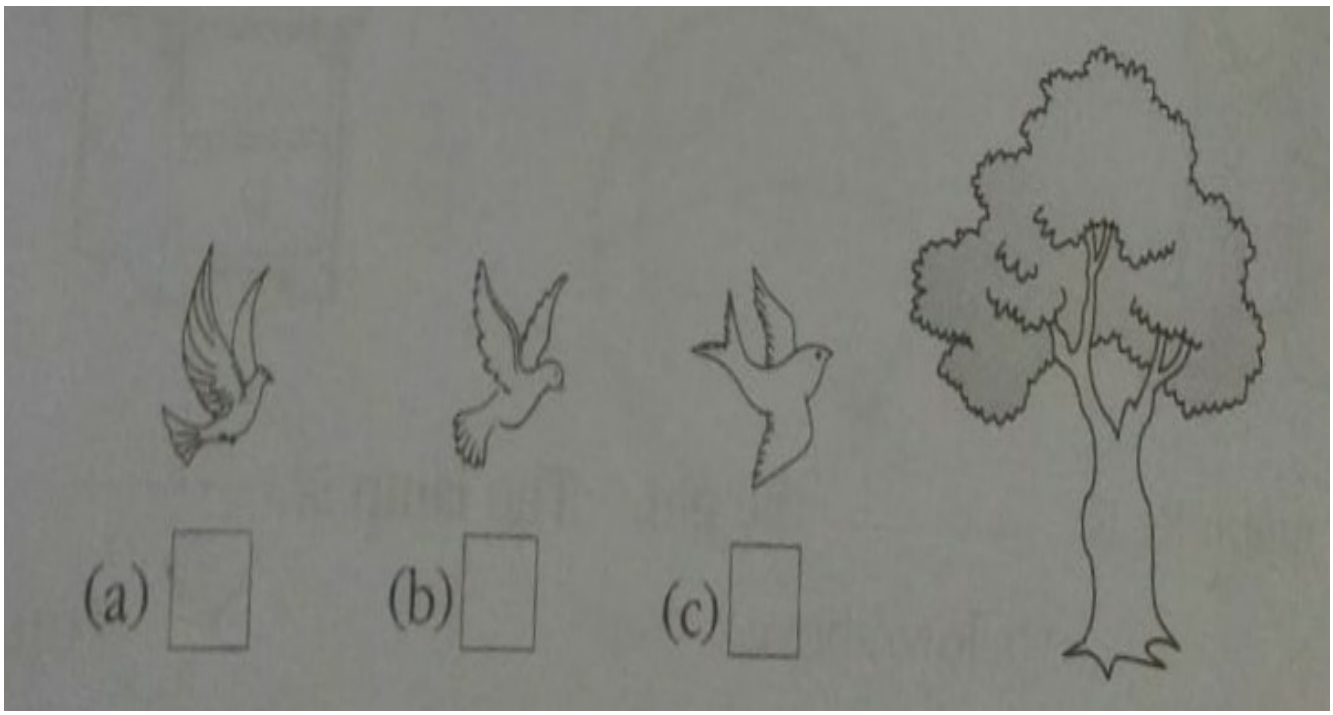

Q5: fill in the blanks

1. The lamp is _____ on the table. (On/ under)

2.The fan is _____ the table.(above/below)

3.The rat is _____ the table .(under/on)

4.The table is _____ the fan.(below/above)